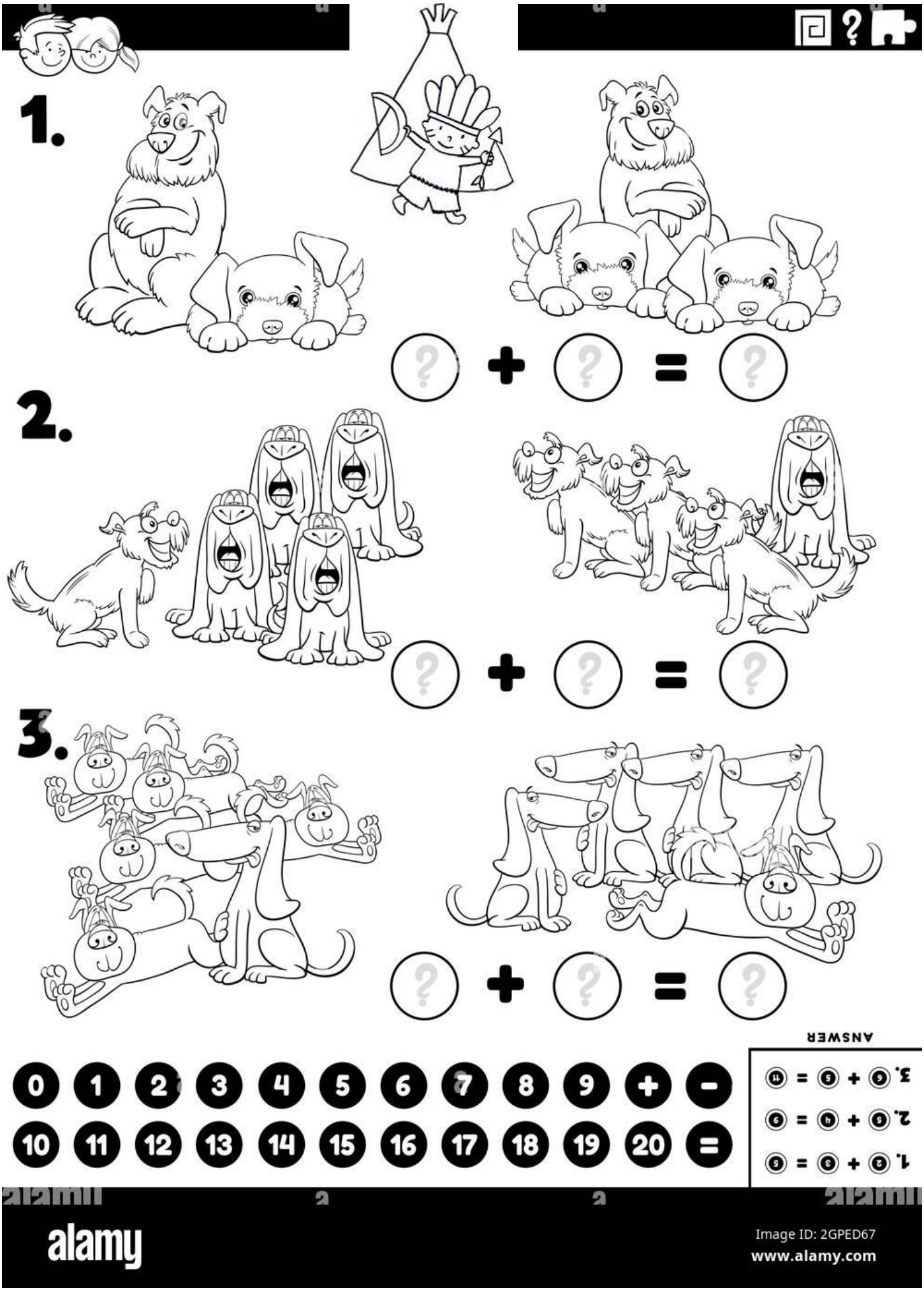

alamy
Image ID: 2GPED67
www.alamy.com